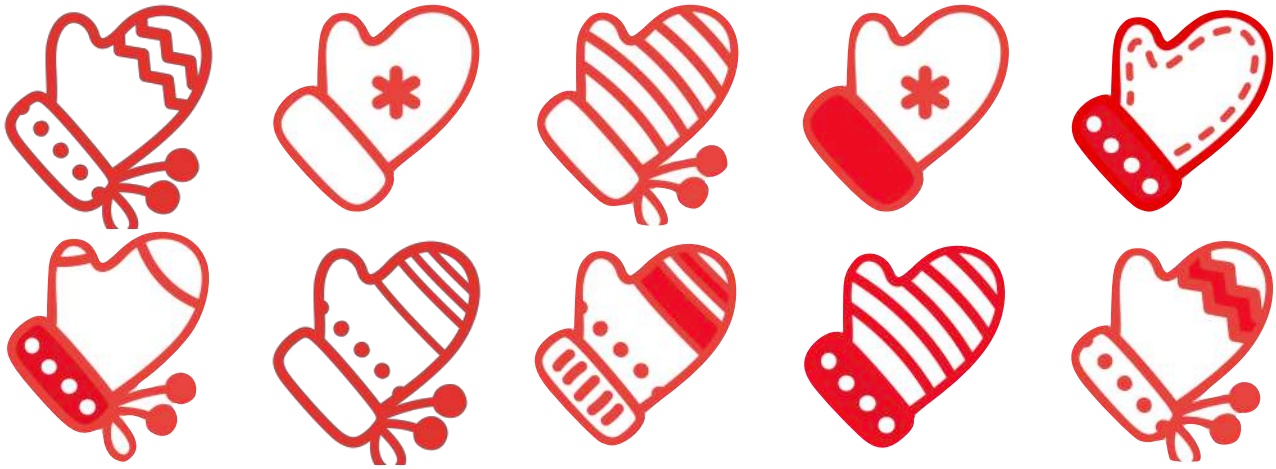

Find two mittens that match.

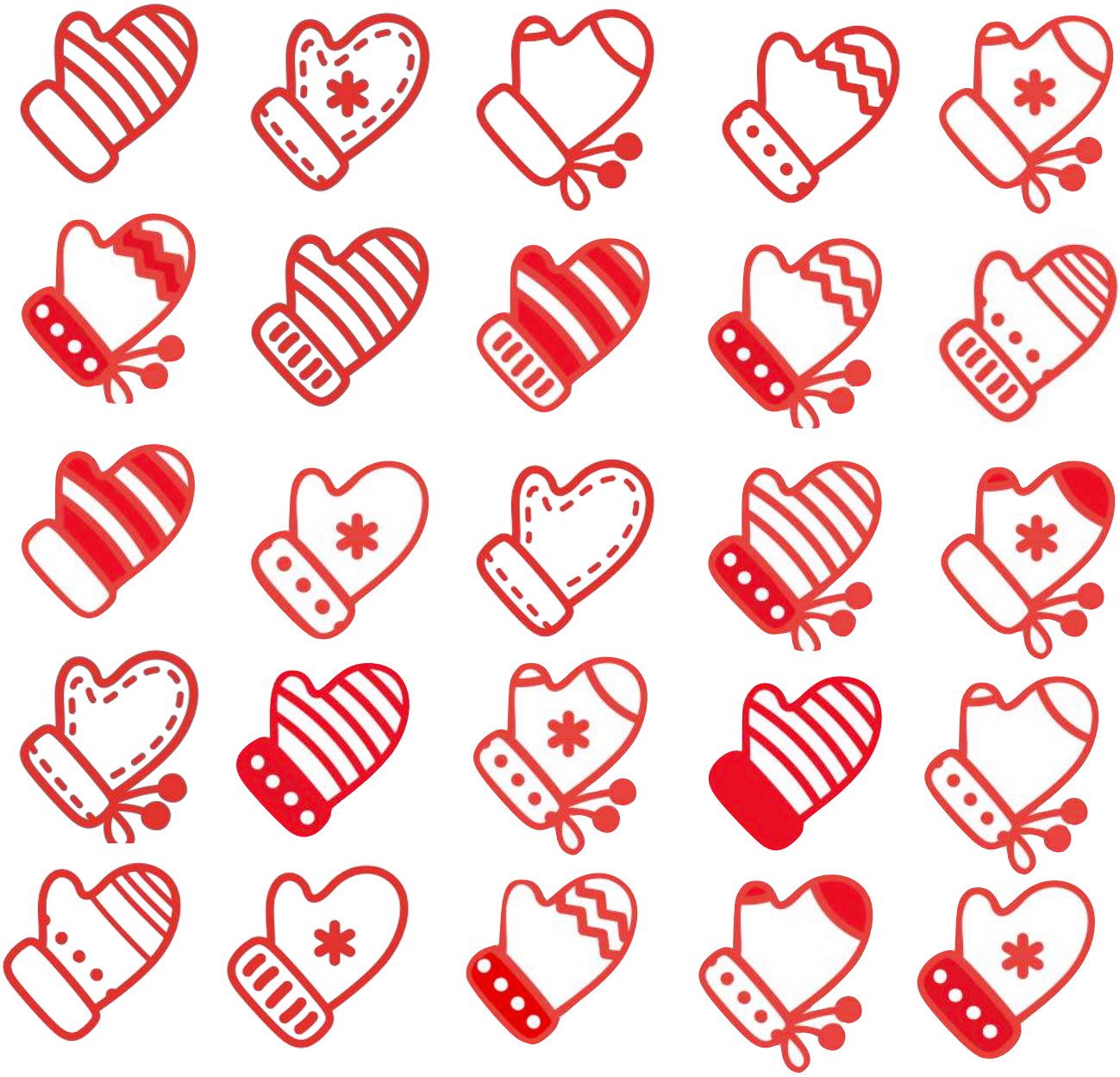

Please visit www.flandersfamily.info for more free printables

Which mitten comes next?

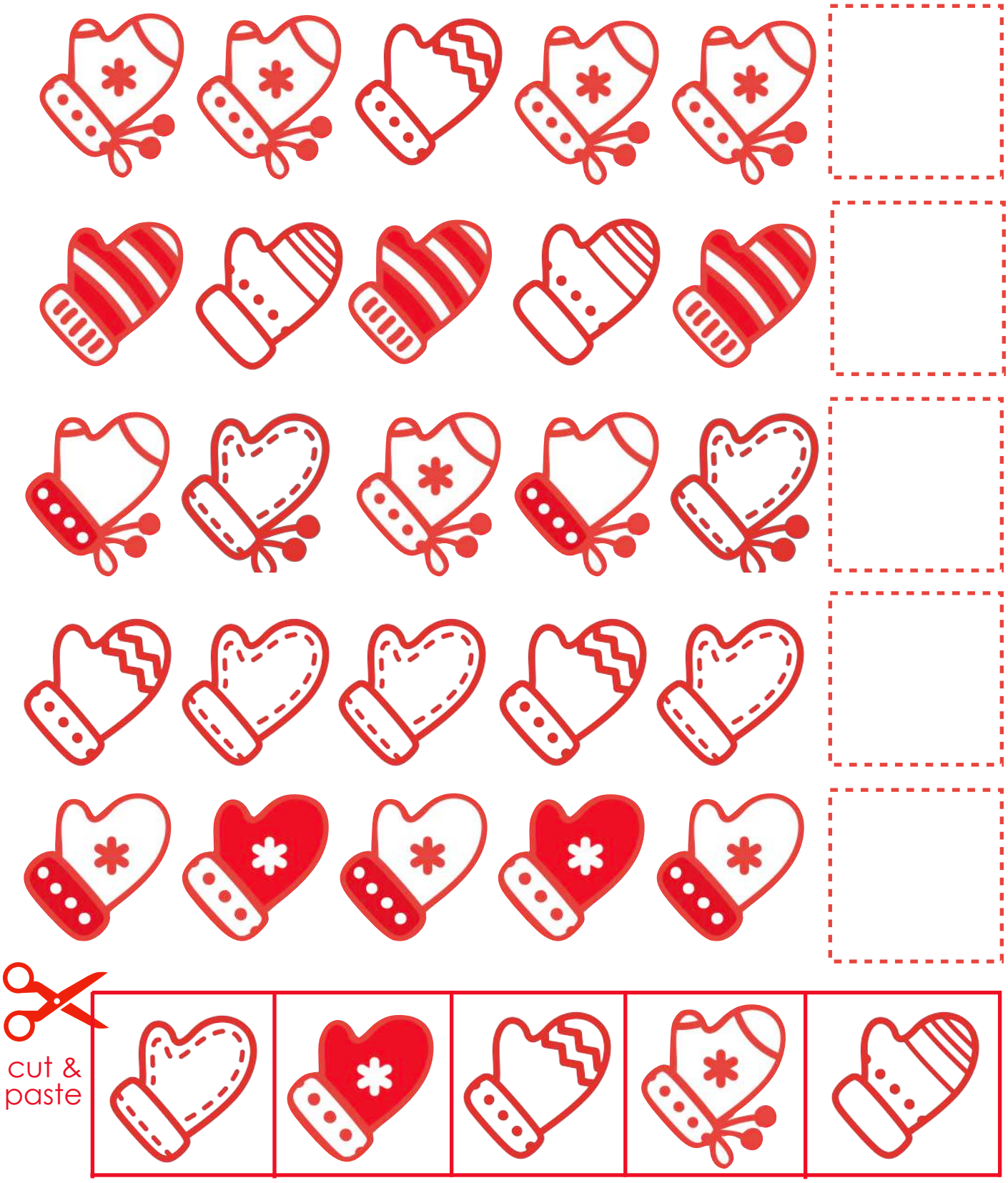

Please visit www.flandersfamily.info for more free printables

Circle the match in each row:

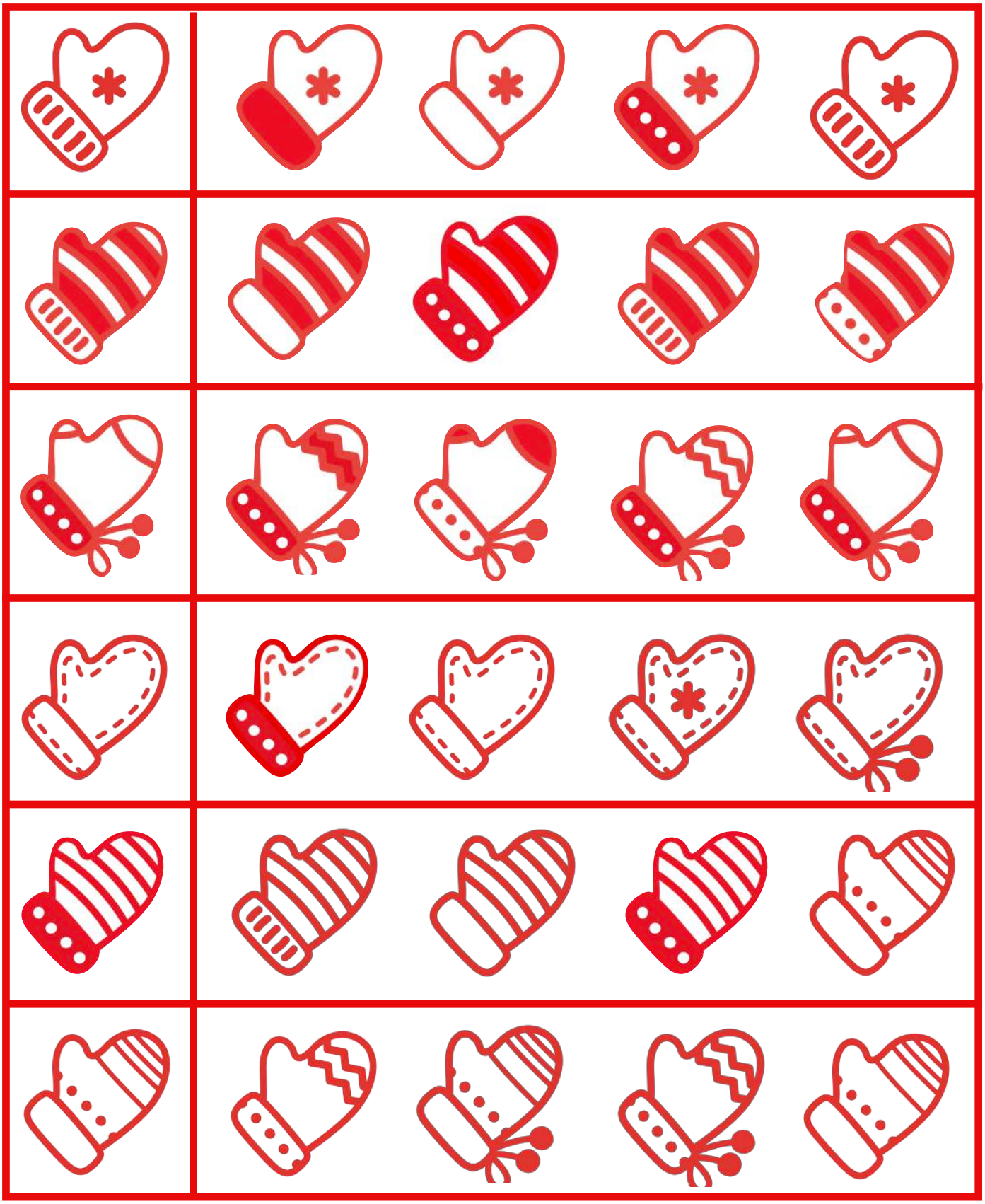

Please visit www.flandersfamily.info for more free printables

How many mittens can you find?

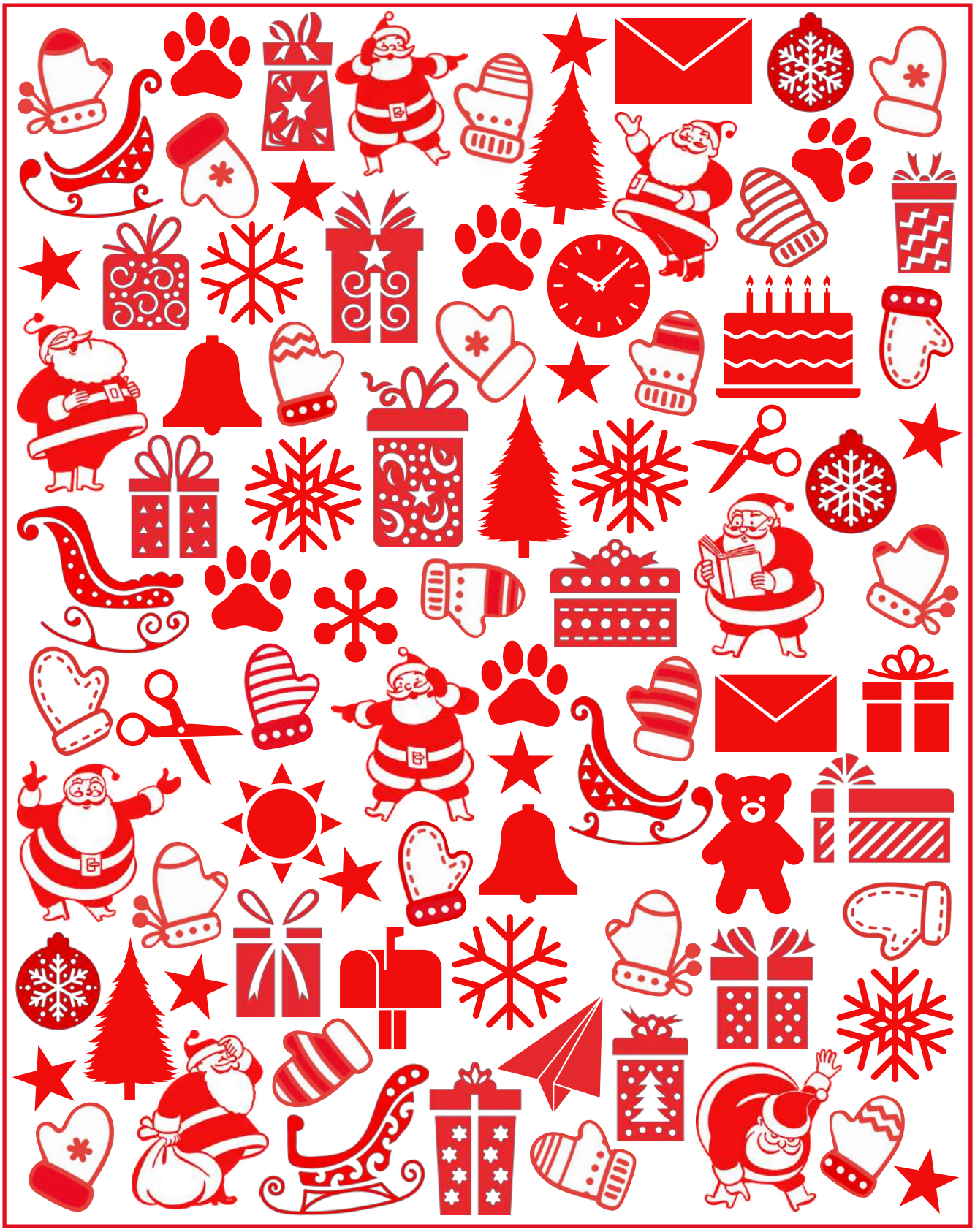

Pair each mitten with its mate:

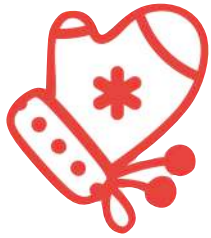
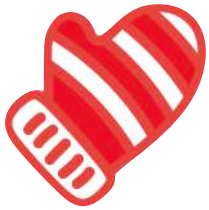
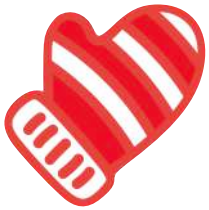
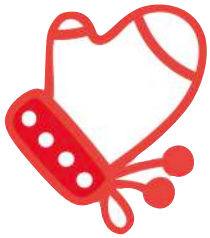
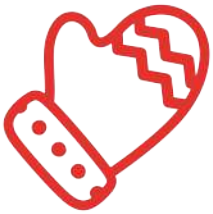
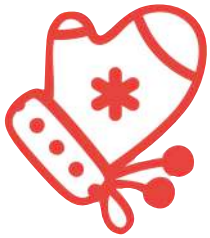
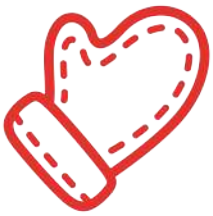
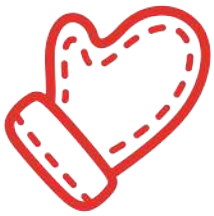
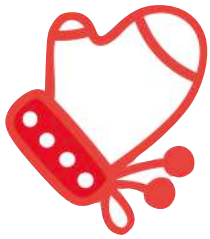
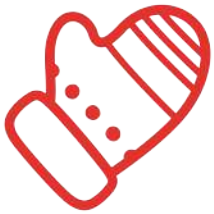
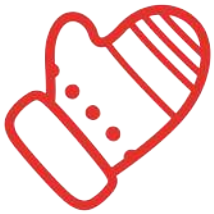
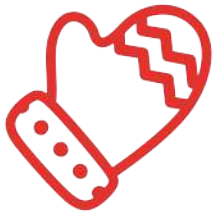

Please visit www.flandersfamily.info for more free printables

Find the total number of mittens:

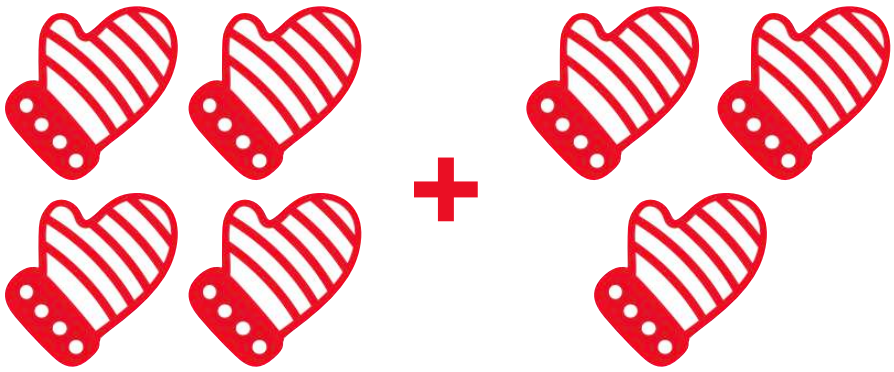

+ = ☐ mittens

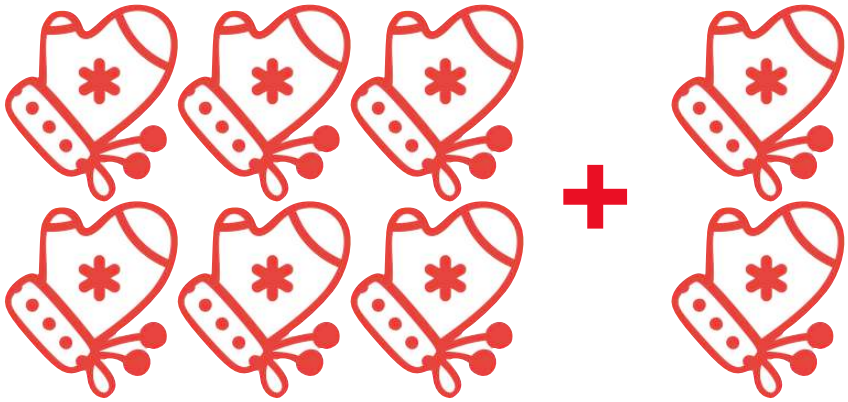

+ = ☐ mittens

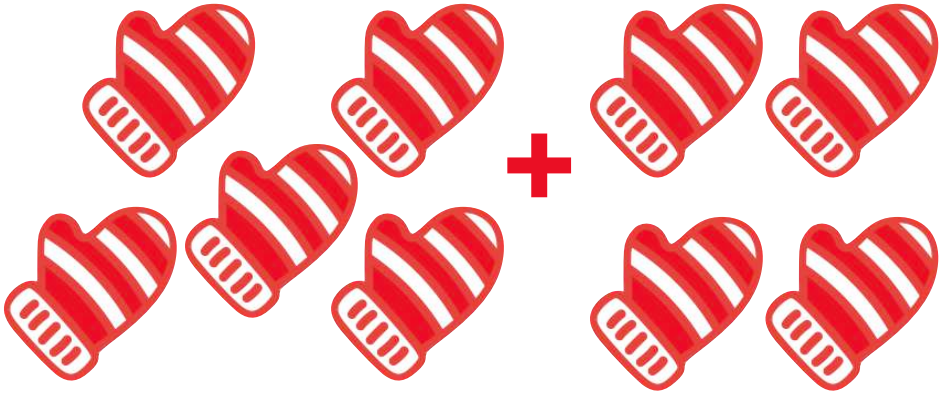

+ = ☐ mittens

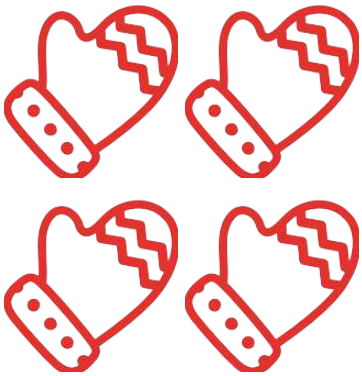

+ 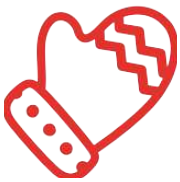 = ☐ mittens

Please visit www.flandersfamily.info for more free printables

Find the total number of mittens:

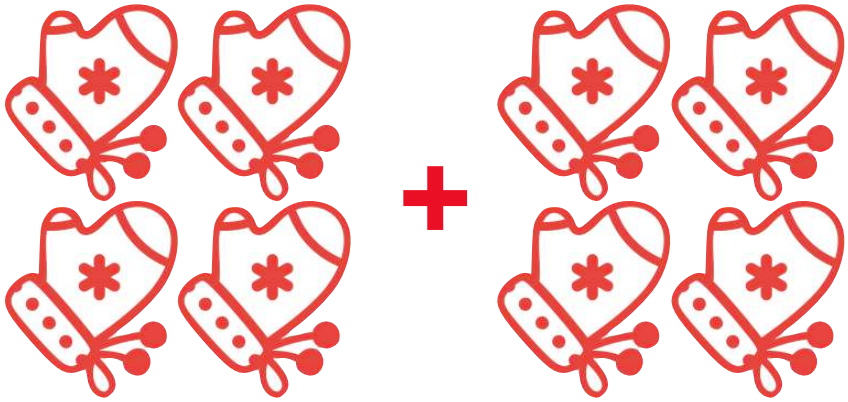

+ = ☐ mittens

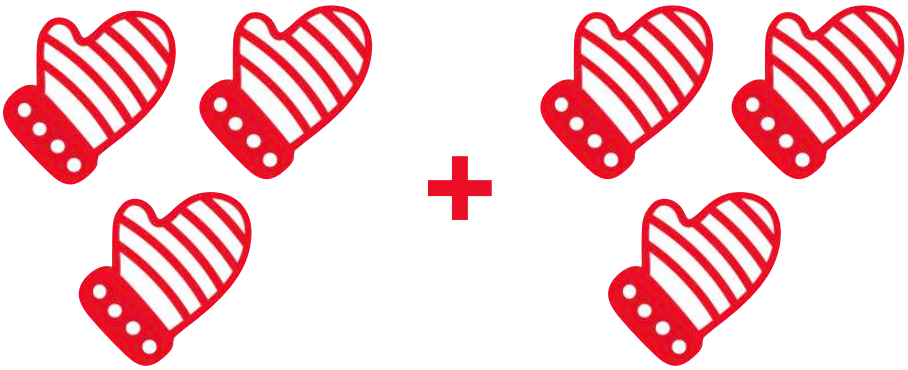

+ = ☐ mittens

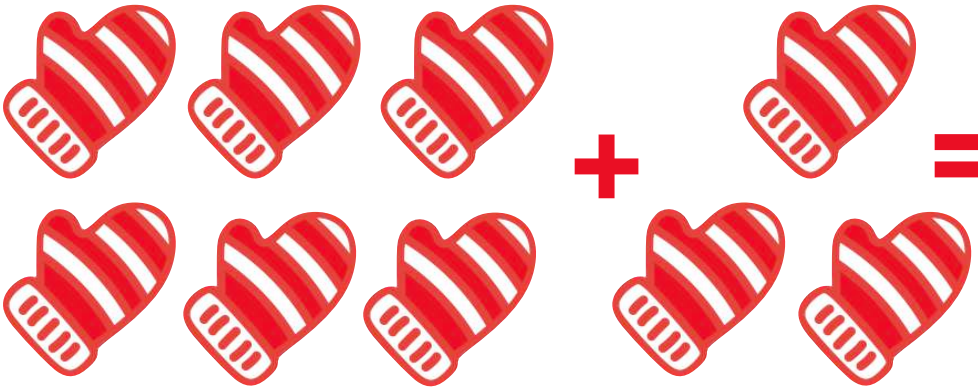

+ = ☐ mittens

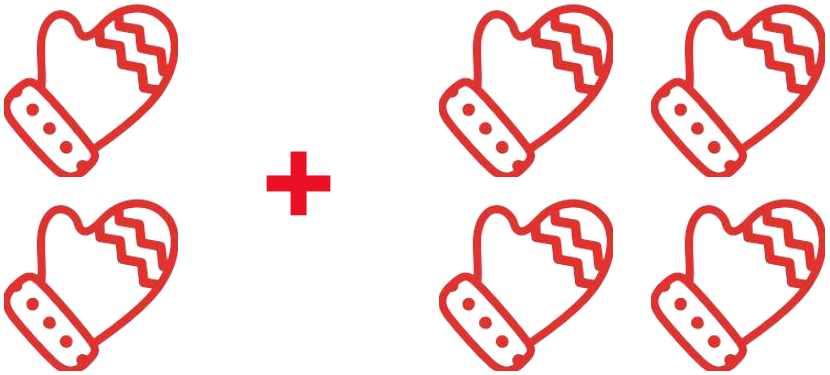

+ = ☐ mittens

Please visit www.flandersfamily.info for more free printables

Count the total number of mittens:

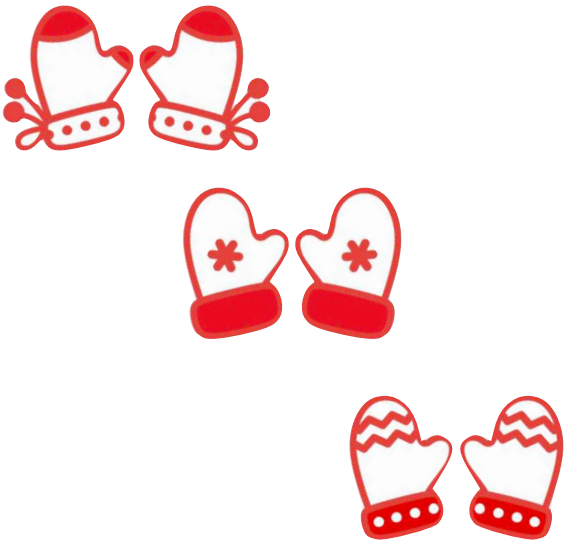

3 x 2 = ☐

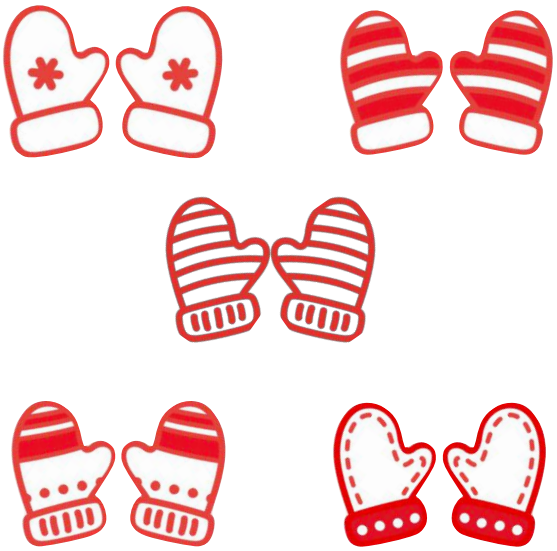

5 x 2 = ☐

Count how many pairs of mittens:

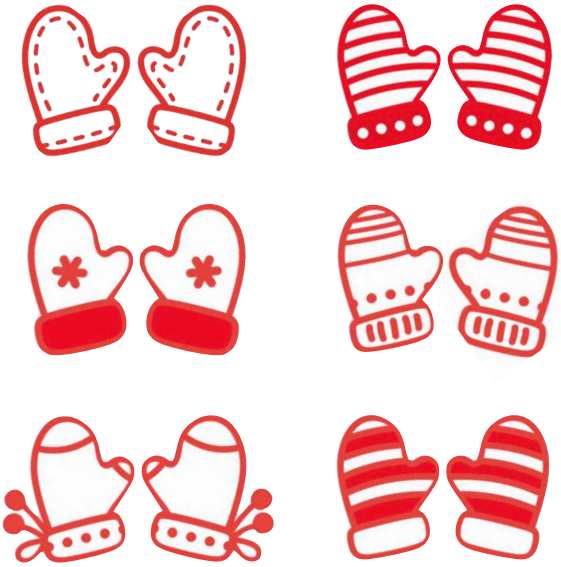

☐ x 2 = 12

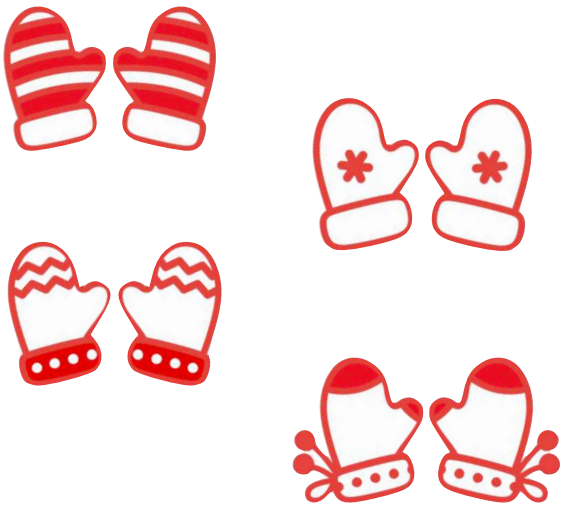

☐ x 2 = 8

Please visit www.flandersfamily.info for more free printables

Design your own mittens:

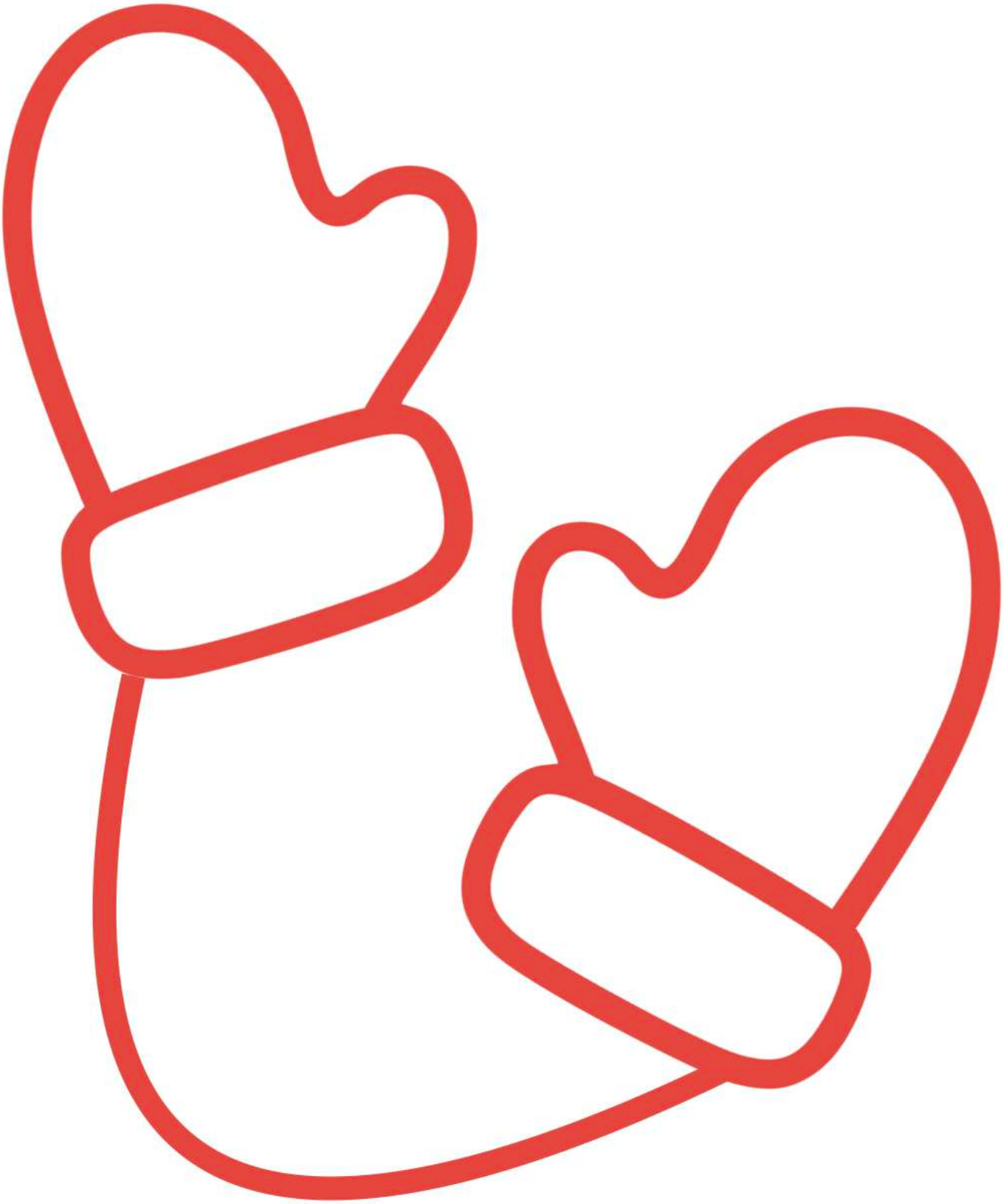

Please visit www.flandersfamily.info for more free printables

Winter Mitten Answer Key

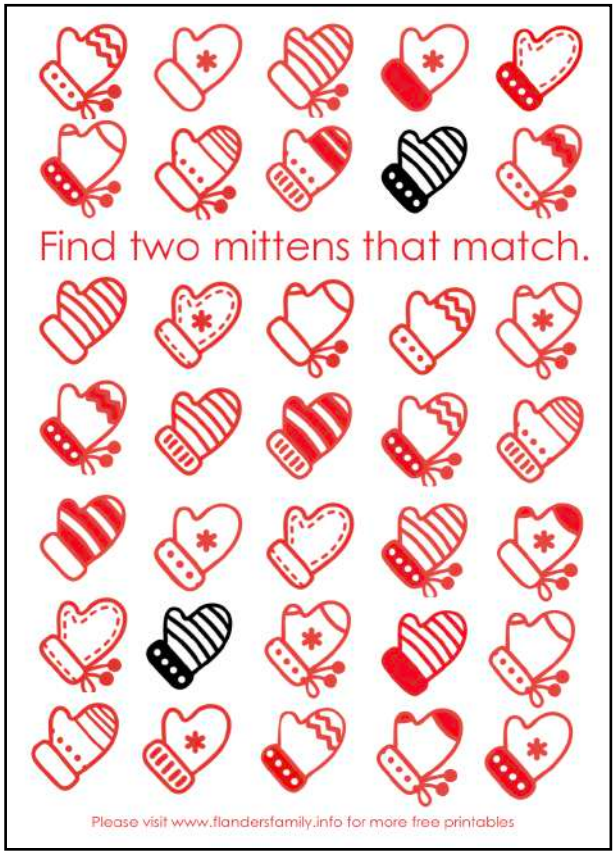

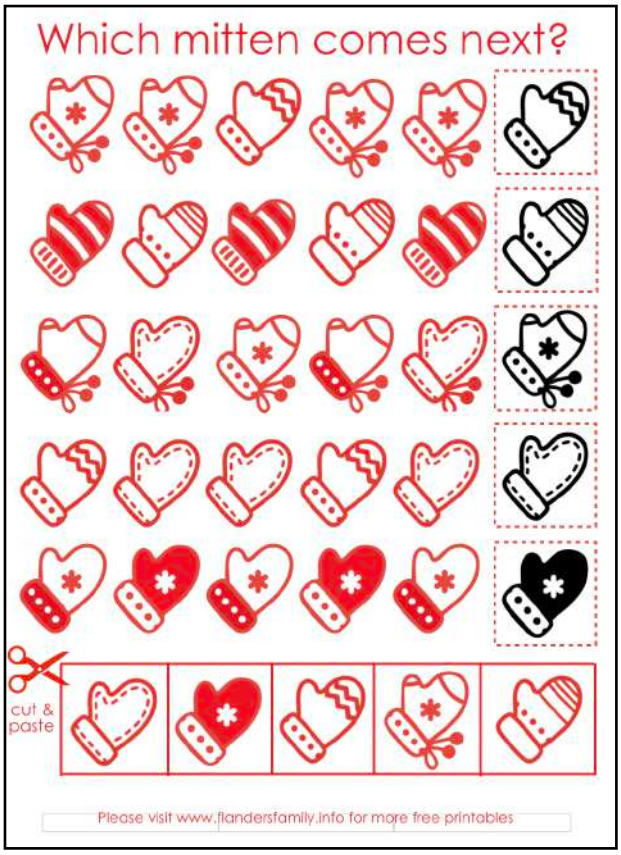

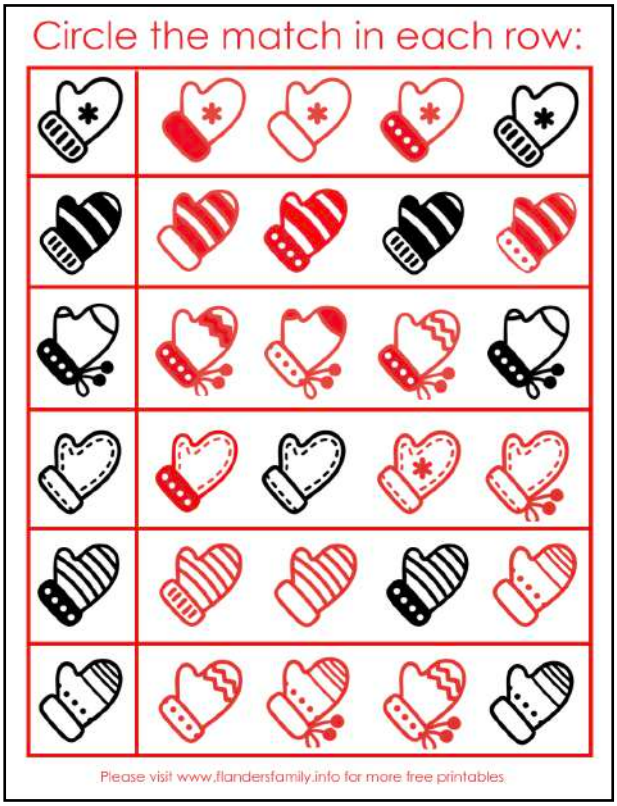

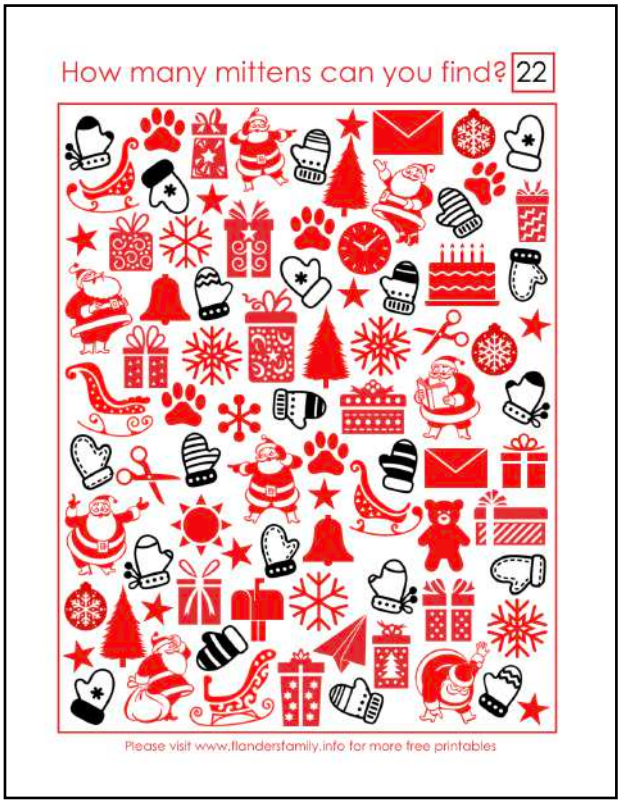

Winter Mitten Answer Key

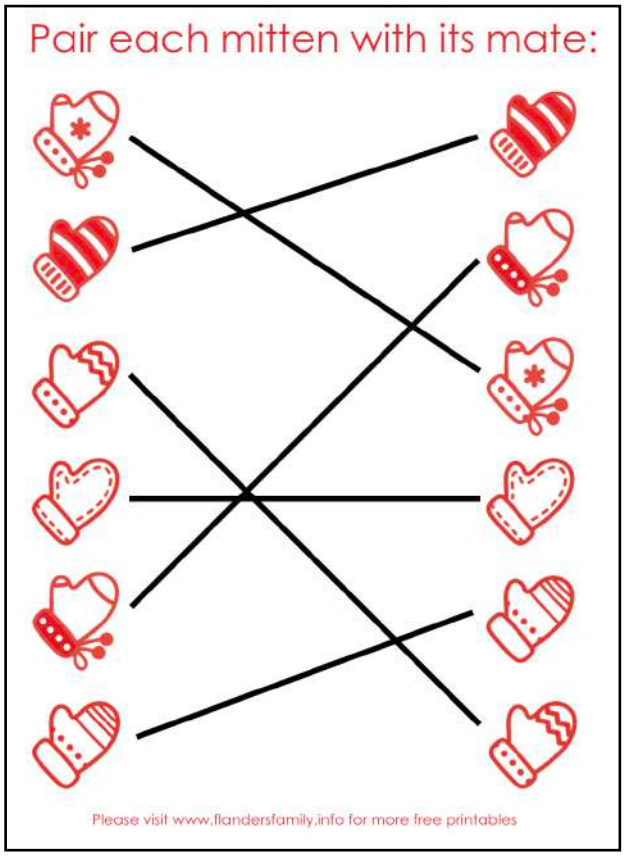

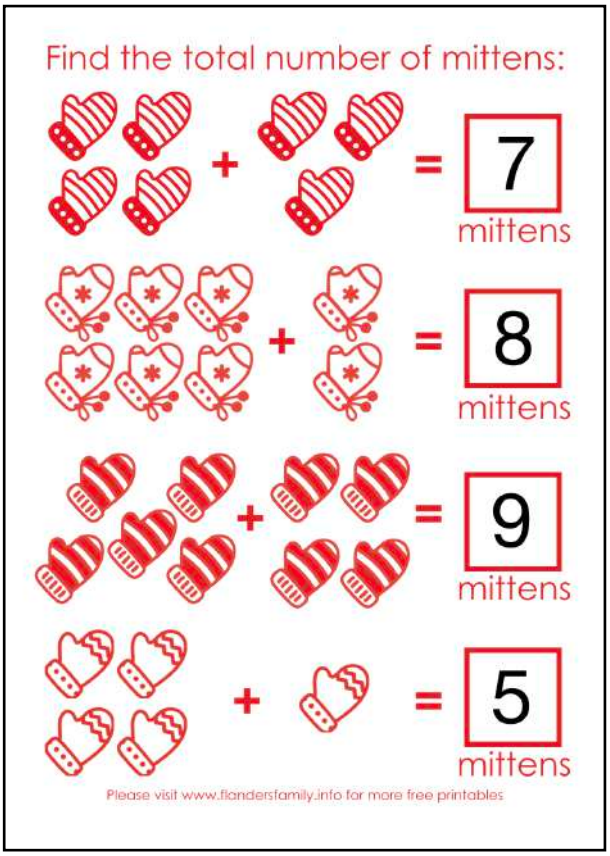

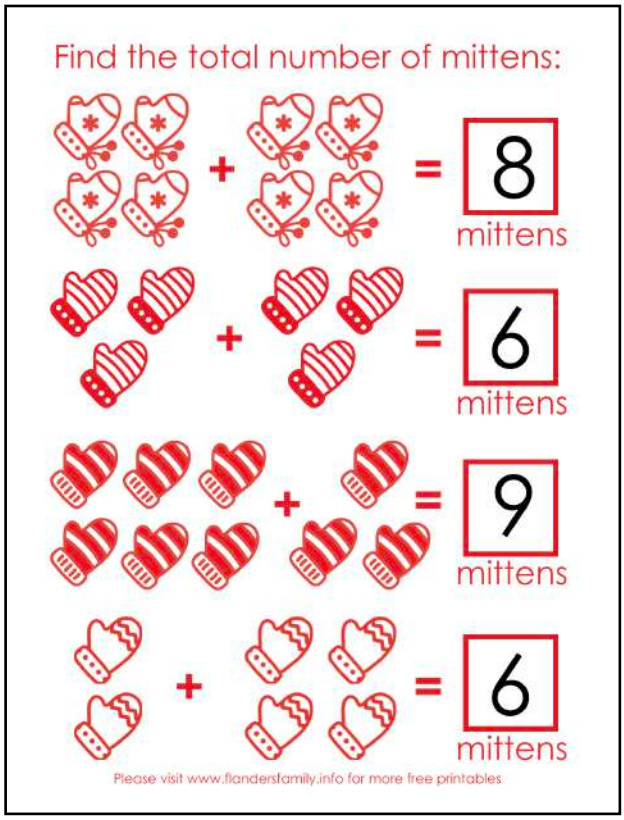

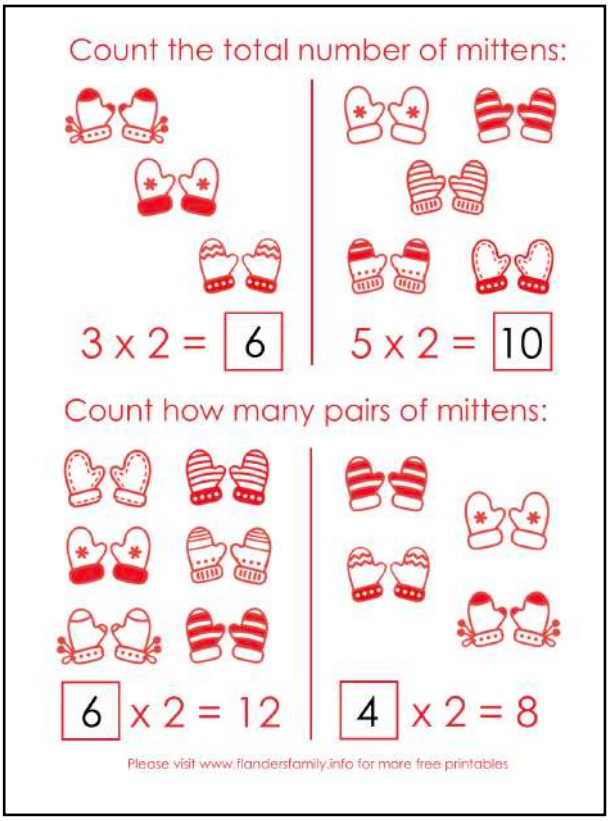